EXAM 1
Art 290: Ancient Greek and Roman Art
Fall 2022
9/14/2022

30 points total, 15% of final grade

For each question, identify the time period in which the piece was made then and give a brief (1-2 sentence) answer. Each question is 1 point unless otherwise noted.

1. Title _____

   Period _____

What is this type of masonry, composed of massive stone blocks, called?

_____

What architectural technique is employed here for making an arch-like vault?

_____

What is the name of this type of structure and what was its primary function? (2 points)

_____

_____

2. Title _____

   Period _____

Identify the scene depicted on the neck of this vase.

_____

How does vase differ from vases made for the same function in the previous period? How is it similar? (2 points)

_____

_____

_____

3. Title _____

   Period _____

What are the main features that define this statue type? (2 points)

_____

_____

What other culture likely influenced this sculpture type and what elements show this influence? (2 points)

_____

_____

_____

4. Title _____

   Period _____

What culture of this period produced these objects?

_____

What was one context in which they were commonly found?

_____

5. Title _____

   Period _____

How does this female statue type differ from the corresponding male type?

_____

Describe the head of this statue. What style does this represent? (Hint: It's named as a mythological figure.) (2 points)

_____

_____

_____

6. Title _____

   Period _____

What was the function of this vase? / In what context was it used?

_____

_____

What can the shape and decoration of this vase tell us about the person it was made for?

_____

_____

1.

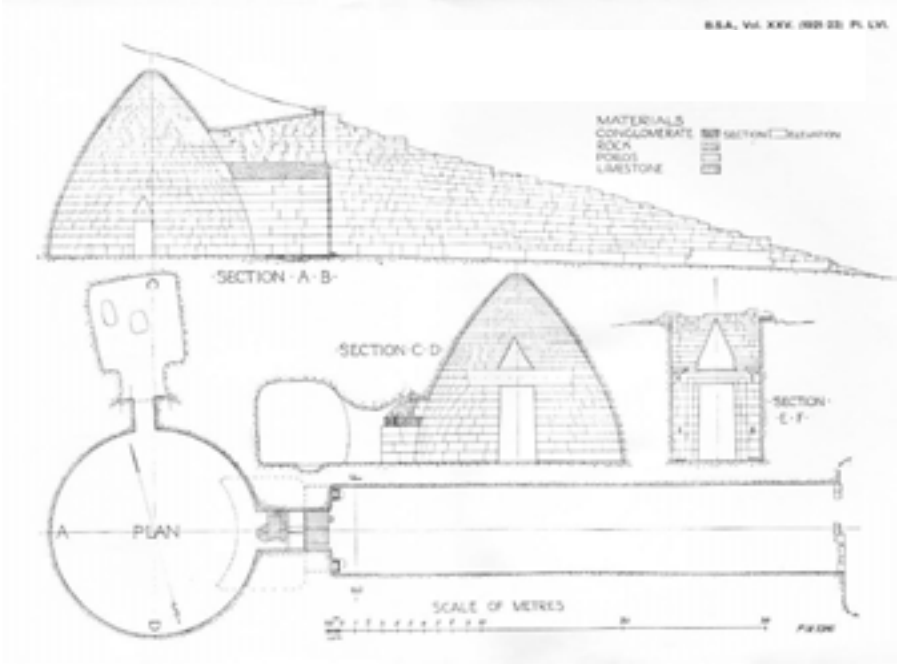

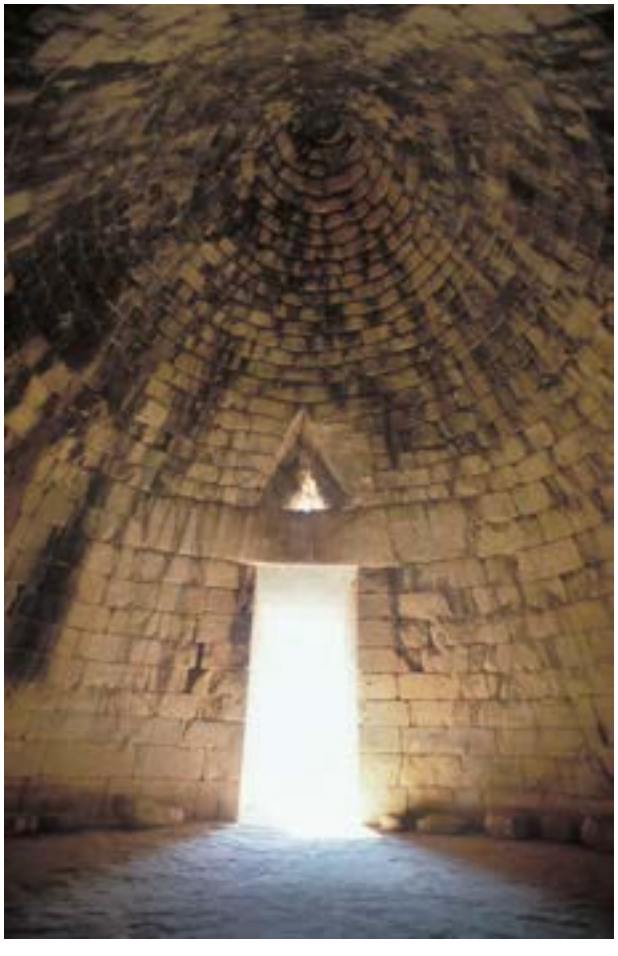

MATERIALS
CONGLOMERATE
ROCK
POROS
LIMESTONE
SECTION · A · B ·
SECTION · C · D ·
SECTION · E · F ·
PLAN
A
B
C
SCALE OF METRES

2.

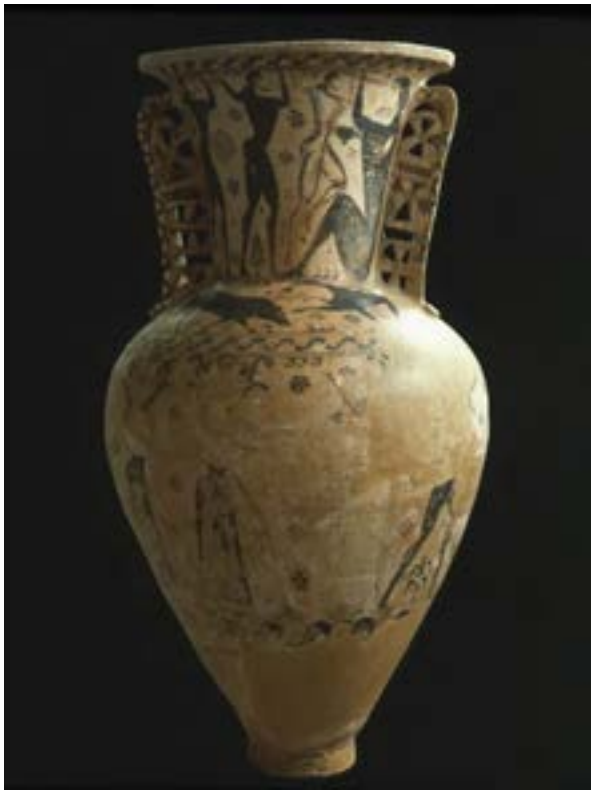

3.

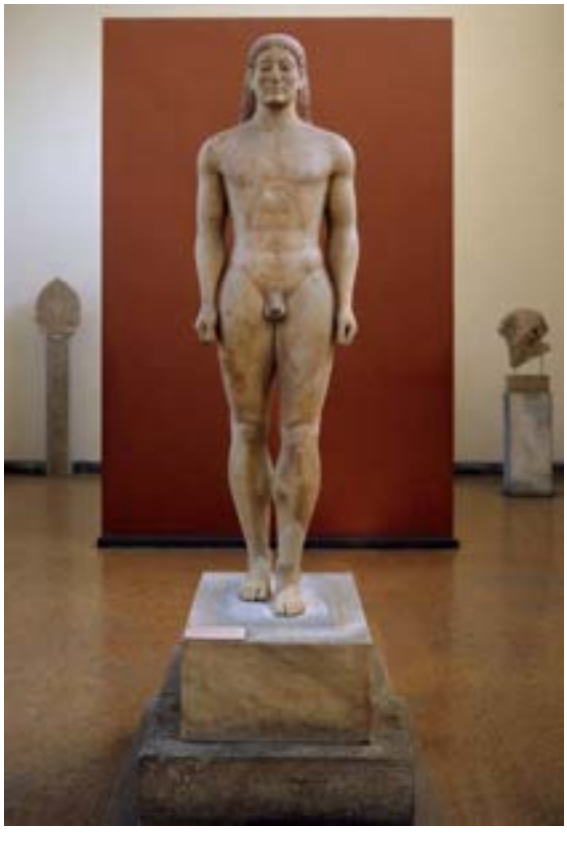

4.

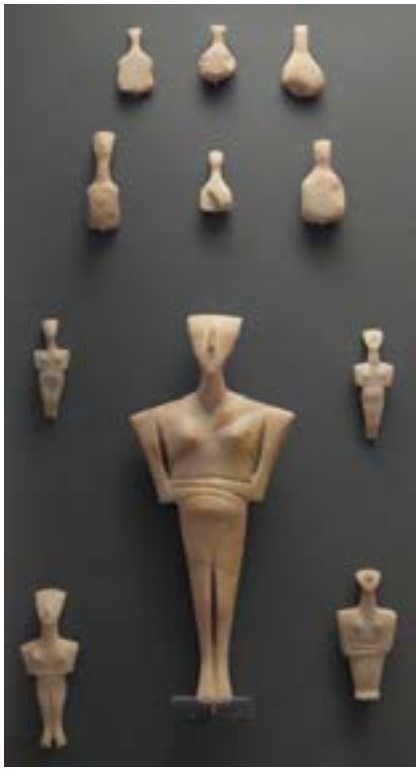

5.

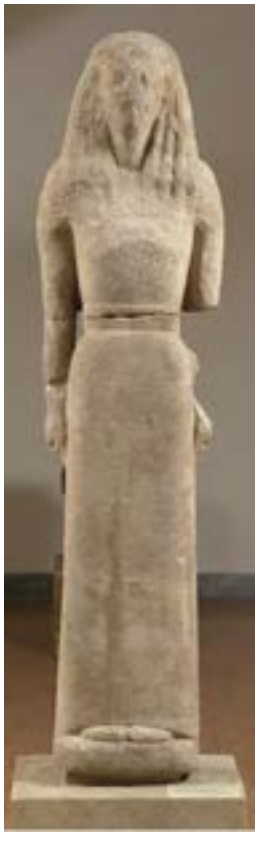

6.

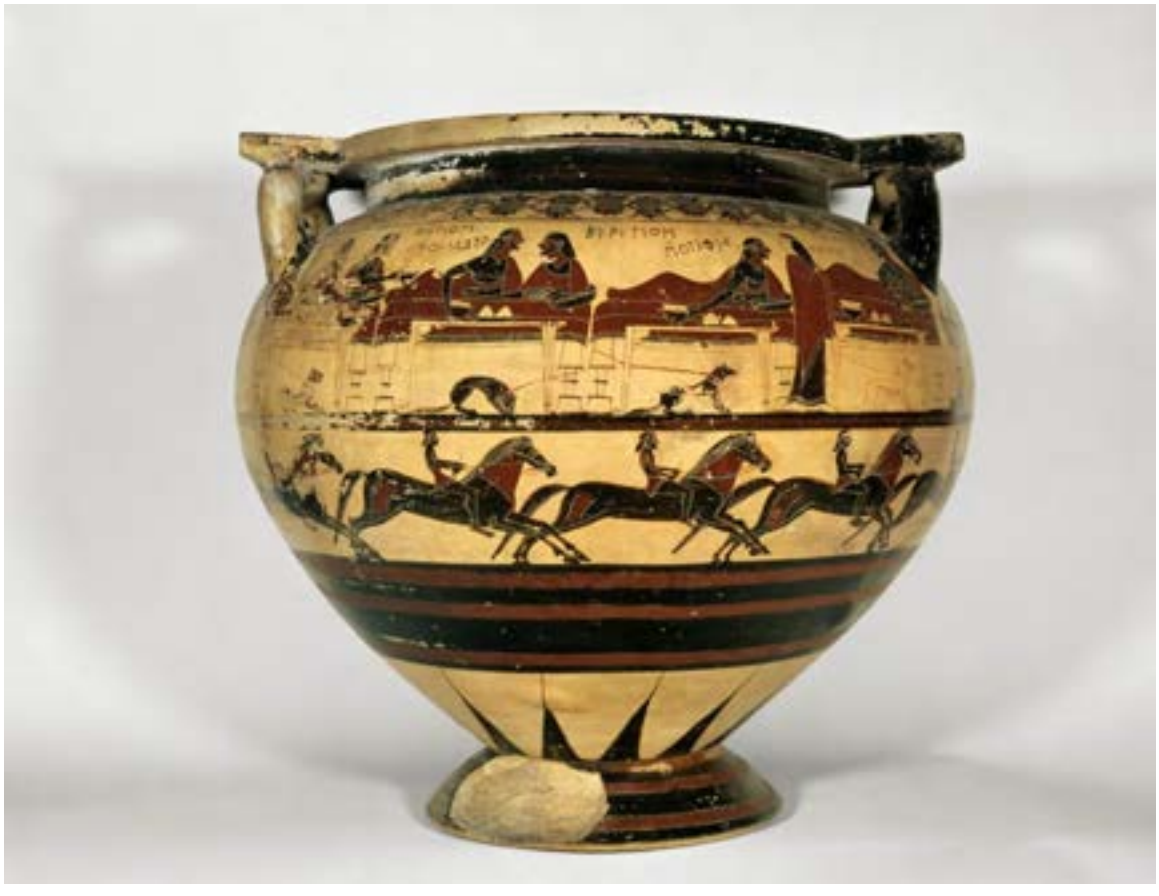